Date: _____

I can solve problems in context including perimeter and shape

1) There are 400 girls in a school. There are 100 more boys than girls. How many boys and girls are there in the school in total?

_____

2)

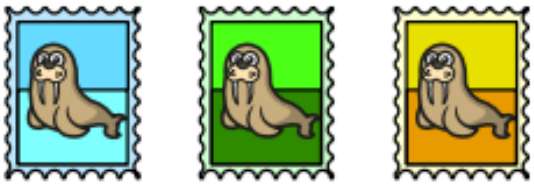

Nijah collects stamps. She has 526 stamps. She collects 3 more. How many stamps does she have now? _____

_____

3)

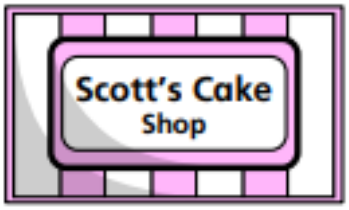

Scott sells cakes. The Shop starts with 295 cakes.

a) On Monday Scott bakes 400 more cakes and sells 100 cakes. How many cakes does he have at the end of Monday?

_____

b)

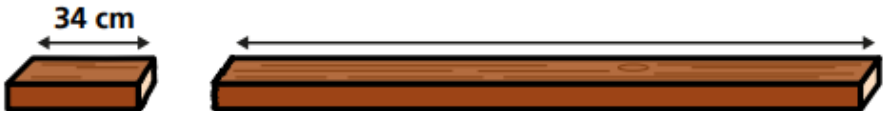

On Tuesday he bakes 300 cakes. At the end of Tuesday, he has 195 cakesleft. How many cakes does Scott sell?

_____

_____

_____

_____

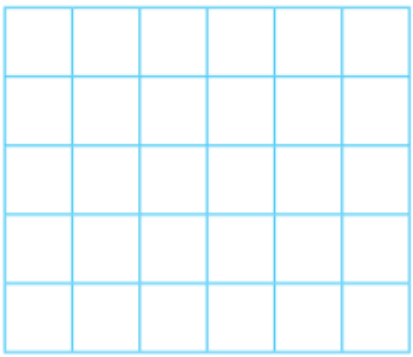

4) Esther has a piece of wood 255 cmlong. She cuts it into 2

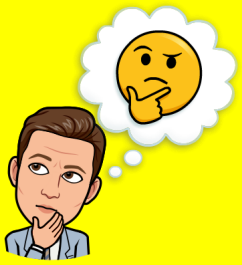

Challenge:

Explain why it is a good idea to estimate before you try to answer a question.