W.c. 21.9.20

I can count objects

I can recognise two

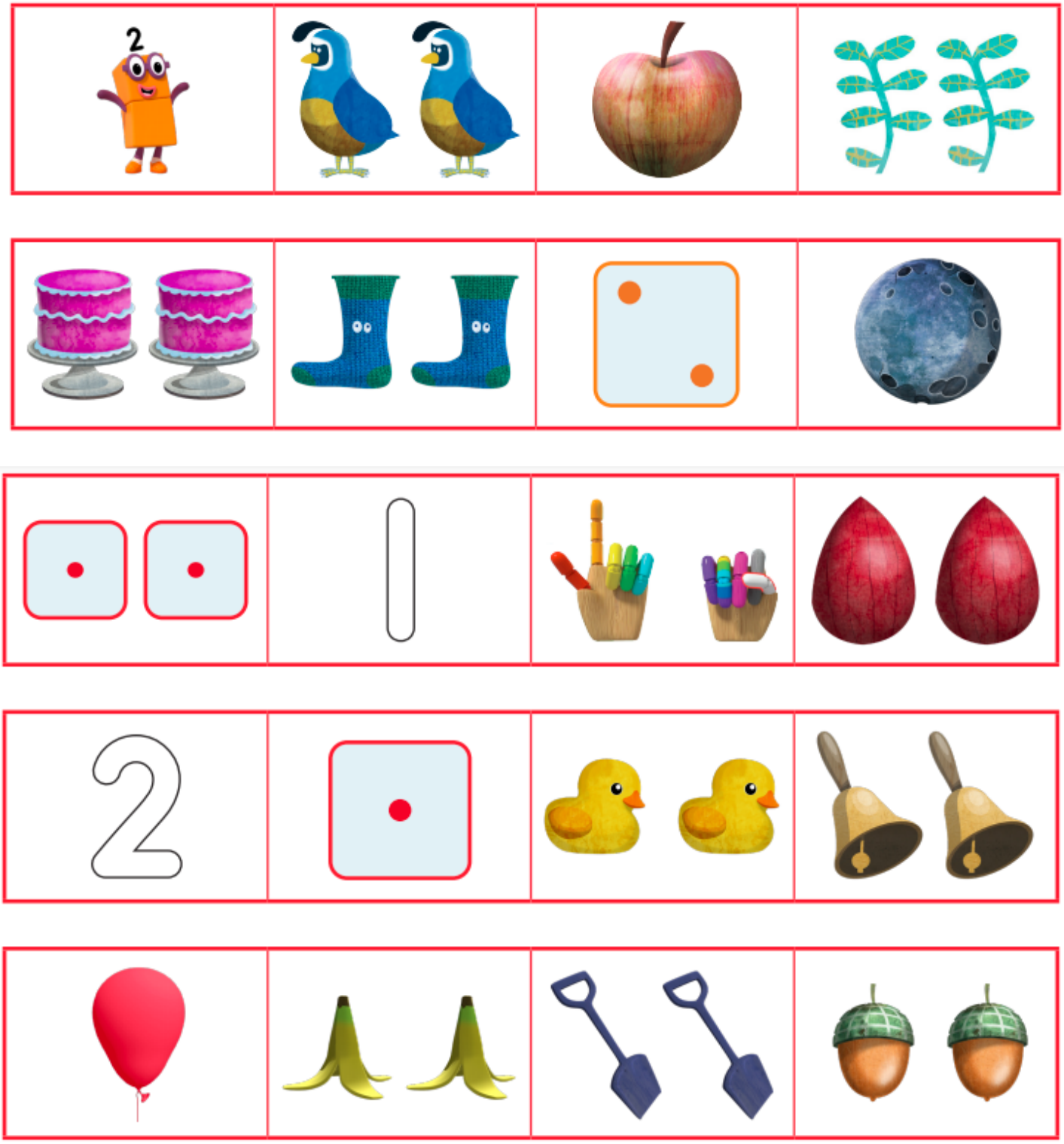

Look at the pictures. Can you spot the odd one out in each row?

W.c. 21.9.20

I can count objects

I can recognise two

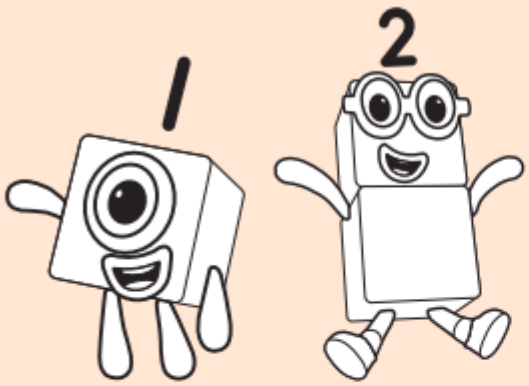

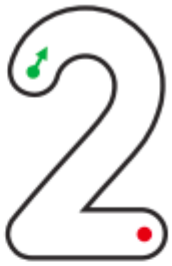

Colour in Number Two.

Put **2** dots on the dice.

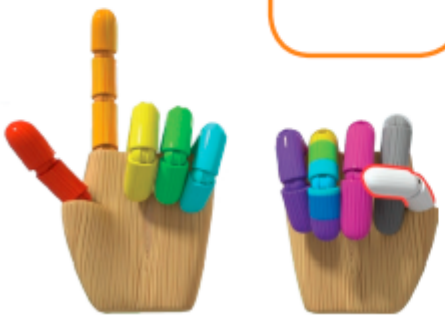

How many fingers are being shown?

Circle all the number **2**s.

1 2 1 2

2 1 2

Draw **2** objects in the ten-frame.

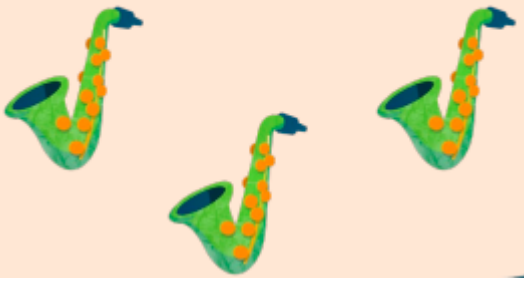

Circle **2** saxophones.

W.c. 28.9.20

I can count objects

I can recognise one, two and three

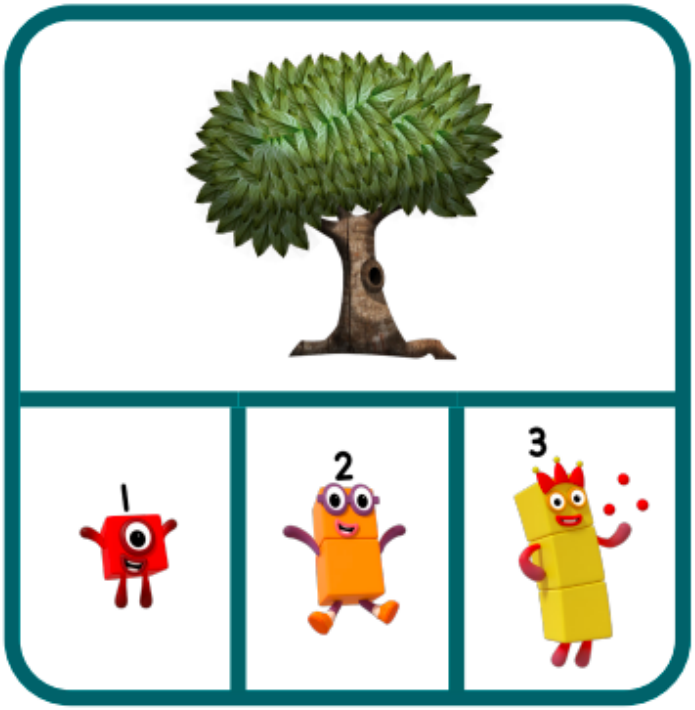

Count the number of objects in the picture. Circle the correct Numberblock to show how many objects there are.

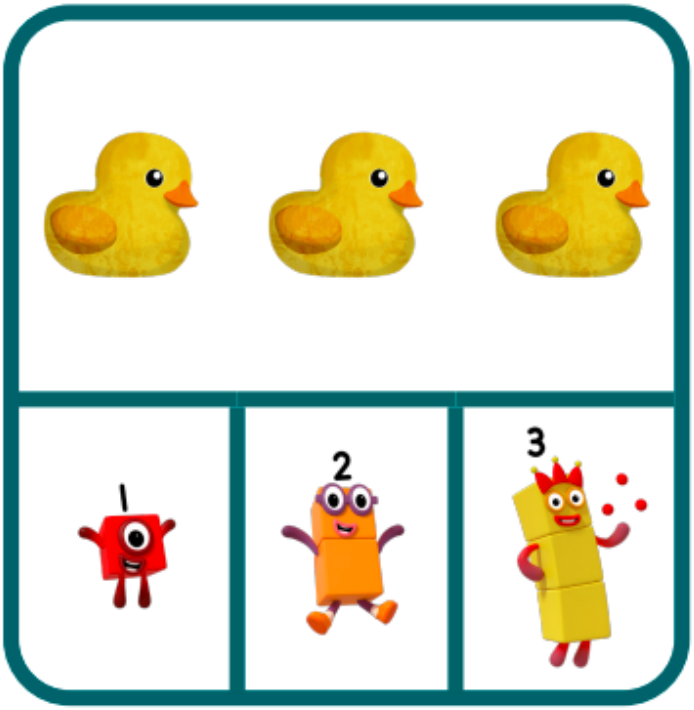

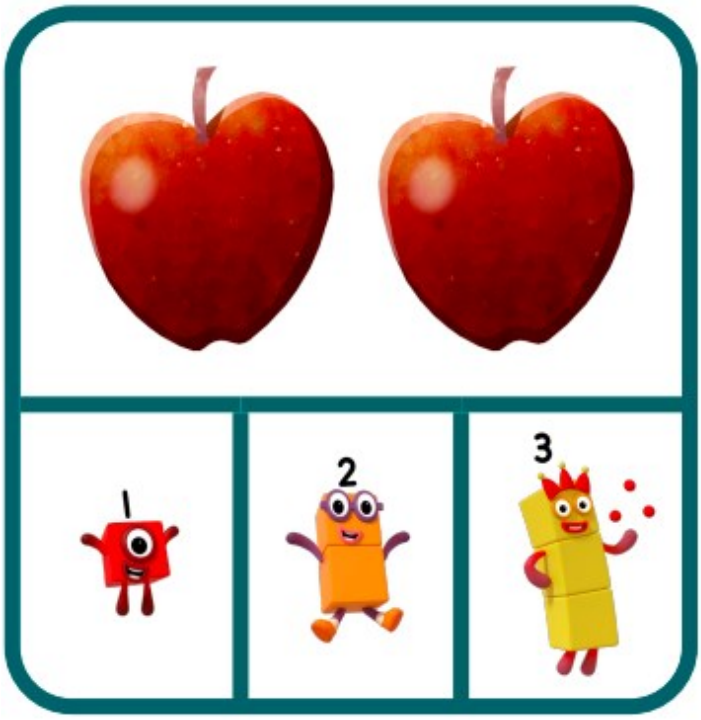

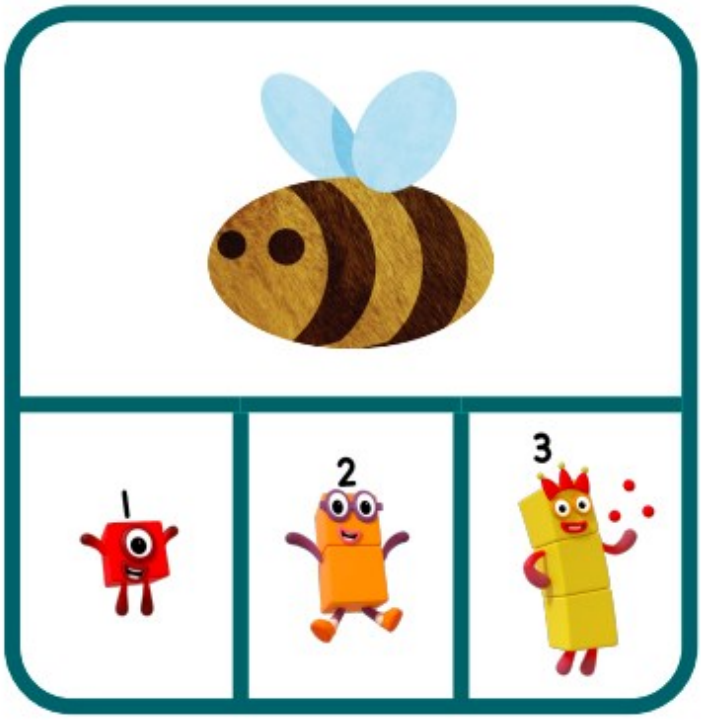

W.c. 28.9.20

I can count objects

I can recognise two and three

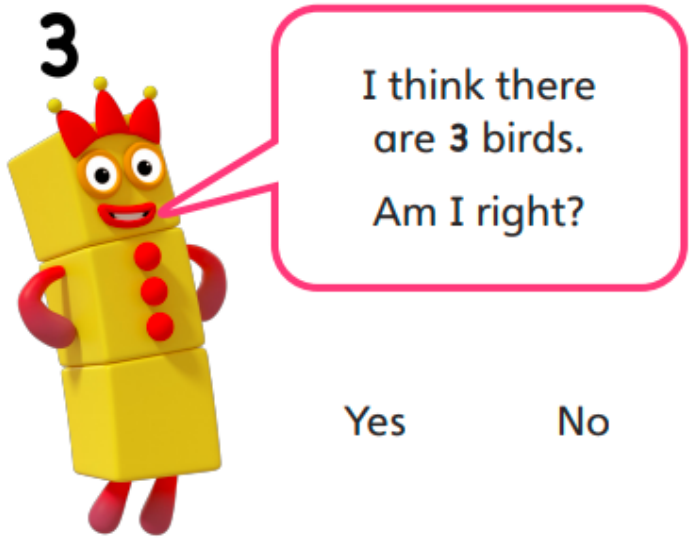

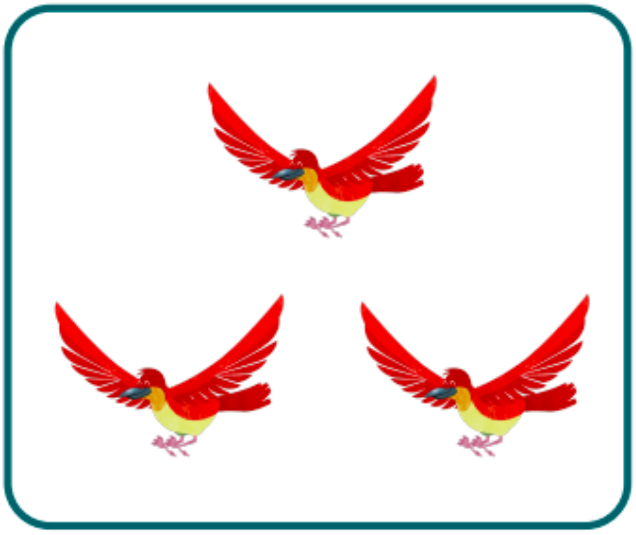

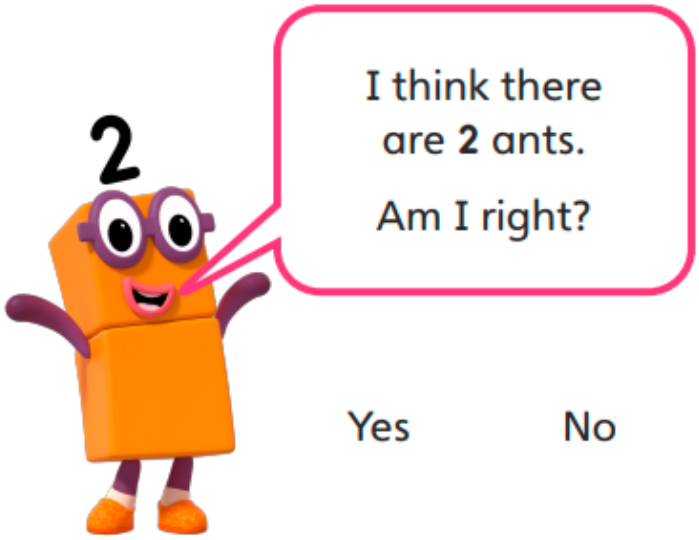

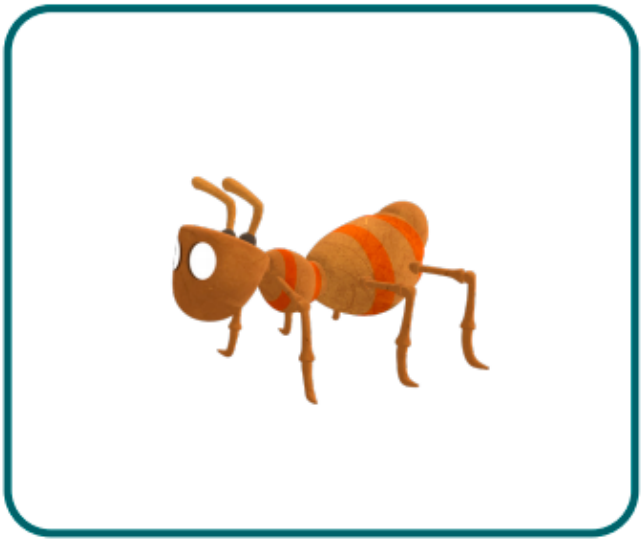

The Numberblocks have been counting how many objects there are. Are they right? Help them check.